National 2 Quick Test

Q1. For each of these patterns, fill in the next 2 numbers:

a) 2, 4, 6, 8, 10, 12, 14, ..., ...

b) 33, 30, 27, 24, 21, 18, ..., ...

(4 marks)

Q2. Fill in the missing numbers in the lists below:

a) 4, ... , 12, 16, ... , 24

b) 35, ..., 25, 20, ... , 10

(4 marks)

Q3.

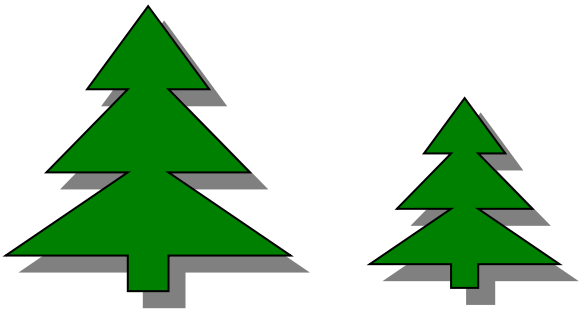

Which tree is shorter , A or B?

(1 mark)

Answer: _____

Q4. Fill in the missing numbers:

9 metres 35 centimetres = ... m ..... cm = ... cm (2 marks)

Q5. How many metres are in 500cm?

Answer: _____ (1 mark)

Q6.

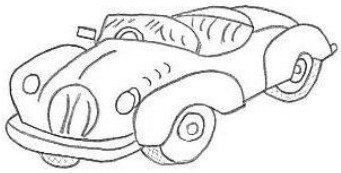

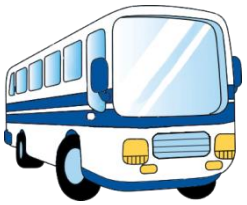

Which is heavier:- a car or a bus?

Answer: _____ (1 mark)

Q7. Put these weights in order.
Start with the lightest.

14kg, 4kg, 11kg (2 marks)

Answer: _____

Q8. Fill in the missing number to make the sum correct.

a) 5 + ___ = 9

b) 15 — _____ = 11

c) ____ — 3 = 5

d) _____ + 30 = 35

(4 marks)

Q9. Fill in the missing + or — to make the sum correct.

a) 1 ____ 4 = 5

b) 18 ____ 4 = 14

(2 marks)

Q10.

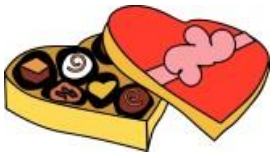

Jodie has a box of 14 chocolates.

She ate some of them.

She then had 6 left.

How many chocolates did Jodie eat?

(2 marks)

Q11. Fill in the missing months below:

May, _____, July, _____, September (2 marks)

Q12. a) What day is it just before Saturday?

Answer: _____

b) What day is it 5 days after Thursday? (2 marks)

Answer: _____

Q13.

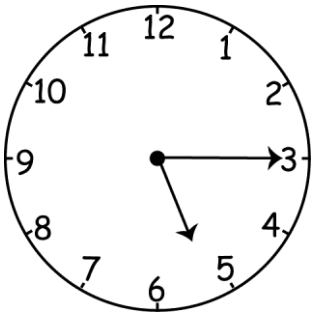

What is the time on the clock

(1 mark)

Answer: _____

Q14.

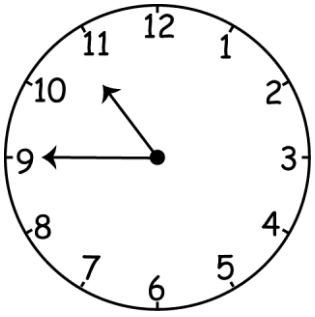

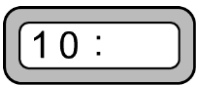

Look at the clock below and complete the digital clock next to it.

(1 mark)

Q15. How many hours is it from quarter to 7 to quarter to 12?

(1 mark)

Answer: _____

[End of Questions]